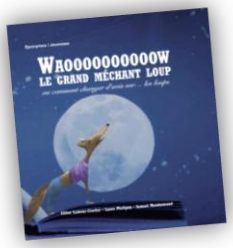

Mathématiques: **Colle** le nombre de loups indiqué pour chaque cercle.

Prénom :.....

2

1

4

3

0

Fiche réalisée par Céline Lamour-Crochet, illustrations de Laure Phelipon avec l'aimable autorisation des éditions Eponymes.

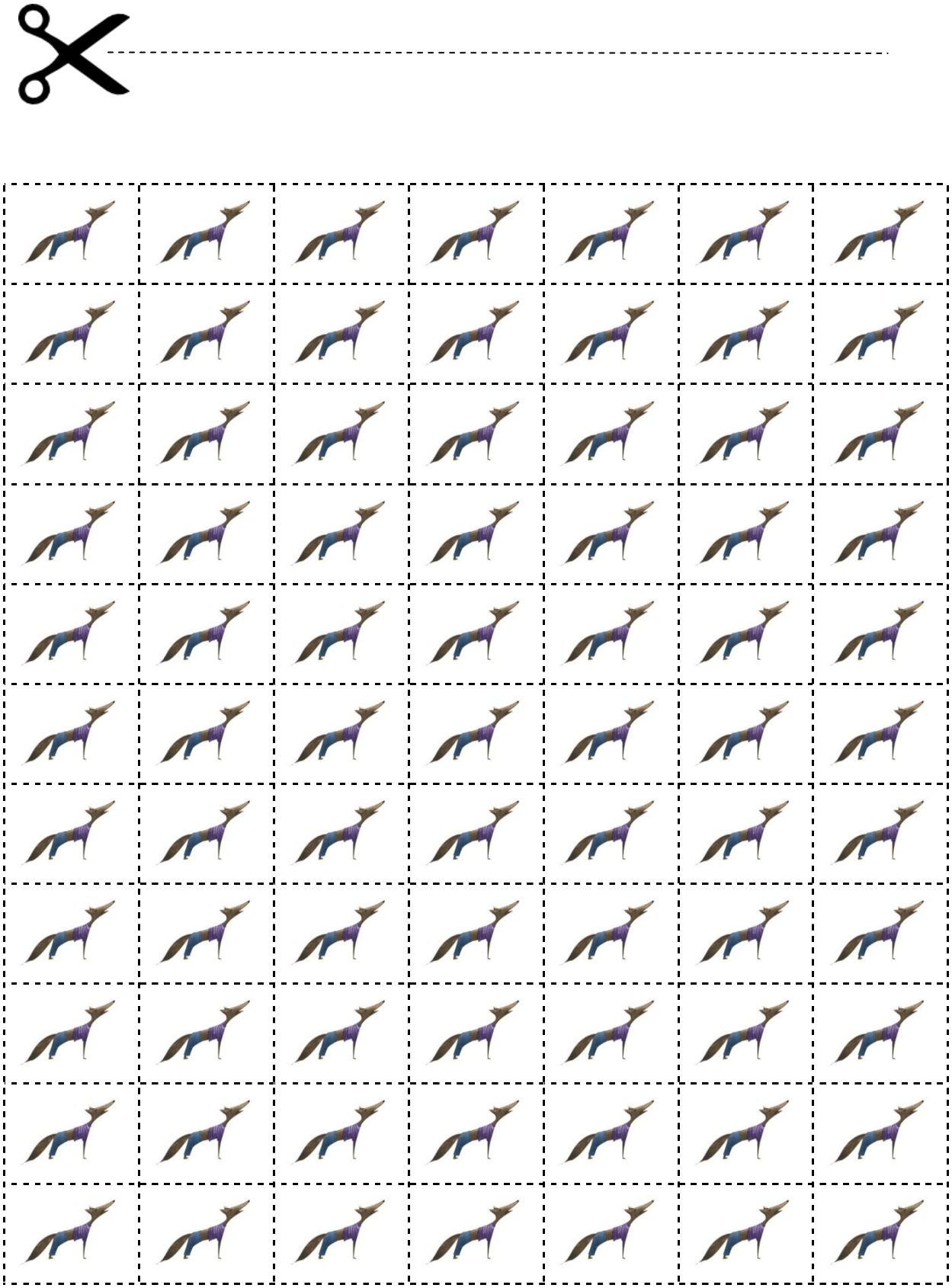

Découpe les loups pour compléter les cercles.

Fiche réalisée par Céline Lamour-Crochet, illustrations de Laure Phelipon avec l'aimable autorisation des éditions Eponymes.